2021 AMC 10B Problems

Problem 1

How many integer values of $\boldsymbol{x}$ satisfy $|\boldsymbol{x}| < \boldsymbol{3\pi}$?

$(\mathbf{A})\ 9 \qquad (\mathbf{B})\ 10 \qquad (\mathbf{C})\ 18 \qquad (\mathbf{D})\ 19 \qquad (\mathbf{E})\ 20$

Problem 2

What is the value of

$$\sqrt{\left(3-2\sqrt{3}\right)^2}+\sqrt{\left(3+2\sqrt{3}\right)^2}\,?$$

$(\mathbf{A})\ 0 \qquad (\mathbf{B})\ 4\sqrt{3}-6 \qquad (\mathbf{C})\ 6 \qquad (\mathbf{D})\ 4\sqrt{3} \qquad (\mathbf{E})\ 4\sqrt{3}+6$

Problem 3

In an after-school program for juniors and seniors, there is a debate team with an equal number of students from each class on the team. Among the 28 students in the program, 25% of the juniors and 10% of the seniors are on the debate team. How many juniors are in the program?

$(\mathbf{A})\ 5 \qquad (\mathbf{B})\ 6 \qquad (\mathbf{C})\ 8 \qquad (\mathbf{D})\ 11 \qquad (\mathbf{E})\ 20$

Problem 4

At a math contest, 57 students are wearing blue shirts, and another 75 students are wearing yellow shirts. The 132 students are assigned into 66 pairs. In exactly 23 of these pairs, both students are wearing blue shirts. In how many pairs are both students wearing yellow shirts?

$(\mathbf{A})\ 23 \qquad (\mathbf{B})\ 32 \qquad (\mathbf{C})\ 37 \qquad (\mathbf{D})\ 41 \qquad (\mathbf{E})\ 64$

Problem 5

The ages of Jonie's four cousins are distinct single-digit positive integers. Two of the cousins' ages multiplied together give 24, while the other two multiply to 30. What is the sum of the ages of Jonie's four cousins?

$(\mathbf{A})\ 21 \qquad (\mathbf{B})\ 22 \qquad (\mathbf{C})\ 23 \qquad (\mathbf{D})\ 24 \qquad (\mathbf{E})\ 25$

Problem 6

Ms. Blackwell gives an exam to two classes. The mean of the scores of the students in the morning class is 84, and the afternoon class's mean score is 70. The ratio of the number of students in the morning class to the number of students in the afternoon class is $\frac{3}{4}$. What is the mean of the scores of all the students?

$(\mathbf{A})\ 74 \qquad (\mathbf{B})\ 75 \qquad (\mathbf{C})\ 76 \qquad (\mathbf{D})\ 77 \qquad (\mathbf{E})\ 78$

Problem 7

In a plane, four circles with radii 1, 3, 5, and 7 are all tangent to line ℓ at the same point A, but they may be on either side of ℓ. Region S consists of all the points that lie inside exactly one of the four circles. What is the maximum possible area of region S ?

$(\mathbf{A})\ 24\pi \qquad (\mathbf{B})\ 32\pi \qquad (\mathbf{C})\ 64\pi \qquad (\mathbf{D})\ 65\pi \qquad (\mathbf{E})\ 84\pi$

Problem 8

Mr. Zhou places all the integers from 1 to 225 into a 15 by 15 grid. He places 1 in the middle square (eighth row and eighth column) and places other numbers one by one clockwise, as

shown in part in the diagram below. What is the sum of the greatest number and the least number that appear in the second row from the top?

$\cdots$	$\cdots$	$\cdots$	$\cdots$	$\cdots$	$\cdots$	$\cdots$
$\cdots$	21	22	23	24	25	$\cdots$
$\cdots$	20	7	8	9	10	$\cdots$
$\cdots$	19	6	1	2	11	$\cdots$
$\cdots$	18	5	4	3	12	$\cdots$
$\cdots$	17	16	15	14	13	$\cdots$
$\cdots$	$\cdots$	$\cdots$	$\cdots$	$\cdots$	$\cdots$	$\cdots$

$(\mathbf{A})\ 367 \qquad (\mathbf{B})\ 368 \qquad (\mathbf{C})\ 369 \qquad (\mathbf{D})\ 379 \qquad (\mathbf{E})\ 380$

Problem 9

The point $\boldsymbol{P(a,b)}$ in the $\boldsymbol{xy}$-plane is first rotated counterclockwise by $\mathbf{90°}$ around the point $(\mathbf{1,5})$ and then reflected about the line $\boldsymbol{y=-x}$. The image of $\boldsymbol{P}$ after these two transformations is at $(\mathbf{-6,3})$. What is $\boldsymbol{b-a}$?

$(\mathbf{A})\ 1 \qquad (\mathbf{B})\ 3 \qquad (\mathbf{C})\ 5 \qquad (\mathbf{D})\ 7 \qquad (\mathbf{E})\ 9$

Problem 10

An inverted cone with base radius 12 cm and height 18 cm is full of water. The water is poured into a tall cylinder whose horizontal base has a radius of 24 cm. What is the height in centimeters of the water in the cylinder?

$(\mathbf{A})\ 1.5 \qquad (\mathbf{B})\ 3 \qquad (\mathbf{C})\ 4 \qquad (\mathbf{D})\ 4.5 \qquad (\mathbf{E})\ 6$

Problem 11

Grandma has just finished baking a large rectangular pan of brownies. She is planning to make rectangular pieces of equal size and shape, with straight cuts parallel to the sides of the pan. Each cut must be made entirely across the pan. Grandma wants to make the same number of interior pieces as pieces along the perimeter of the pan. What is the greatest possible number of brownies she can produce?

$(\mathbf{A})\ 24 \qquad (\mathbf{B})\ 30 \qquad (\mathbf{C})\ 48 \qquad (\mathbf{D})\ 60 \qquad (\mathbf{E})\ 64$

Problem 12

Let $\boldsymbol{N} = \mathbf{34} \cdot \mathbf{34} \cdot \mathbf{63} \cdot \mathbf{270}$. What is the ratio of the sum of the odd divisors of $\boldsymbol{N}$ to the sum of the even divisors of $\boldsymbol{N}$?

$(\mathbf{A})\ 1:16 \qquad (\mathbf{B})\ 1:15 \qquad (\mathbf{C})\ 1:14 \qquad (\mathbf{D})\ 1:8 \qquad (\mathbf{E})\ 1:3$

Problem 13

Let $\boldsymbol{n}$ be a positive integer and d be a digit such that the value of the numeral $\underline{3}\,\underline{2}\,\underline{d}$ in base $\boldsymbol{n}$ equals $\mathbf{263}$, and the value of the numeral $\underline{3}\,\underline{2}\,\underline{4}$ in base $\boldsymbol{n}$ equals the value of the numeral $\underline{1}\,\underline{1}\,\underline{d}\,\underline{1}$ in base six. What is $\boldsymbol{n} + \boldsymbol{d}$?

$(\mathbf{A})\ 10 \qquad (\mathbf{B})\ 11 \qquad (\mathbf{C})\ 13 \qquad (\mathbf{D})\ 15 \qquad (\mathbf{E})\ 16$

Problem 14

Three equally spaced parallel lines intersect a circle, creating three chords of lengths 38, 38, and 34. What is the distance between two adjacent parallel lines?

$(\mathbf{A})\ 5\frac{1}{2} \qquad (\mathbf{B})\ 6 \qquad (\mathbf{C})\ 6\frac{1}{2} \qquad (\mathbf{D})\ 7 \qquad (\mathbf{E})\ 7\frac{1}{2}$

Problem 15

The real number x satisfies the equation

$$x + \frac{1}{x} = \sqrt{5}.$$

What is the value of $x^{11} - 7x^7 + x^3$?

$(\mathbf{A})\ -1 \qquad (\mathbf{B})\ 0 \qquad (\mathbf{C})\ 1 \qquad (\mathbf{D})\ 2 \qquad (\mathbf{E})\ \sqrt{5}$

Problem 16

Call a positive integer an uphill integer if every digit is strictly greater than the previous digit. For example, 1357, 89, and 5 are all uphill integers, but 32, 1240, and 466 are not. How many uphill integers are divisible by 15 ?

$(\mathbf{A})\ 4 \qquad (\mathbf{B})\ 5 \qquad (\mathbf{C})\ 6 \qquad (\mathbf{D})\ 7 \qquad (\mathbf{E})\ 8$

Problem 17

Ravon, Oscar, Aditi, Tyrone, and Kim play a card game. Each person is given 2 cards out of a set of 10 cards numbered $\mathbf{1}, \mathbf{2}, \mathbf{3}, \cdots, \mathbf{10}$. The score of a player is the sum of the numbers of their cards. The scores of the players are as follows: Ravon--11, Oscar--4, Aditi--7, Tyrone--16, Kim--17. Which of the following statements is true?

$(\mathbf{A})$ Ravon was given card 3.
$(\mathbf{B})$ Aditi was given card 3.
$(\mathbf{C})$ Ravon was given card 4.

(**D**) Aditi was given card 4.
(**E**) Tyrone was given card 7.

Problem 18

A fair 6-sided die is repeatedly rolled until an odd number appears. What is the probability that every even number appears at least once before the first occurrence of an odd number?

(**A**) $\frac{1}{120}$ (**B**) $\frac{1}{32}$ (**C**) $\frac{1}{20}$ (**D**) $\frac{3}{20}$ (**E**) $\frac{1}{6}$

Problem 19

Suppose that $\boldsymbol{S}$ is a finite set of positive integers. If the greatest integer in $\boldsymbol{S}$ is removed from $\boldsymbol{S}$, then the average value (arithmetic mean) of the integers remaining is 32. If the least integer in $\boldsymbol{S}$ is *also* removed, then the average value of the integers remaining is 35. If the greatest integer is then returned to the set, the average value of the integers rises to 40. The greatest integer in the original set $\boldsymbol{S}$ is 72 greater than the least integer in $\boldsymbol{S}$. What is the average value of all the integers in the set $\boldsymbol{S}$?

(**A**) 36.2 (**B**) 36.4 (**C**) 36.6 (**D**) 36.8 (**E**) 37

Problem 20

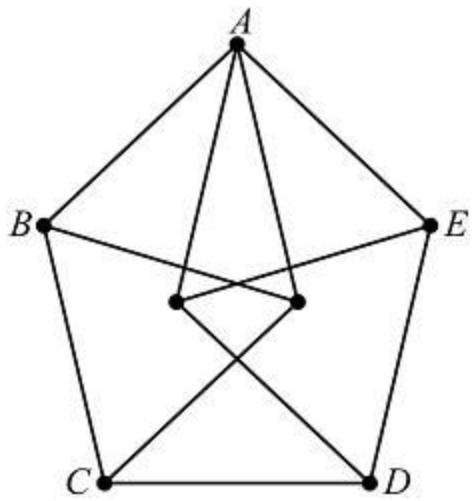

The figure below is constructed from 11 line segments, each of which has length 2. The area of pentagon $\boldsymbol{ABCDE}$ can be written as $\sqrt{\boldsymbol{m}}+\sqrt{\boldsymbol{n}}$, where $\boldsymbol{m}$ and $\boldsymbol{n}$ are positive integers. What is $\boldsymbol{m}+\boldsymbol{n}$?

$(\mathbf{A})\ 20 \qquad (\mathbf{B})\ 21 \qquad (\mathbf{C})\ 22 \qquad (\mathbf{D})\ 23 \qquad (\mathbf{E})\ 24$

Problem 21

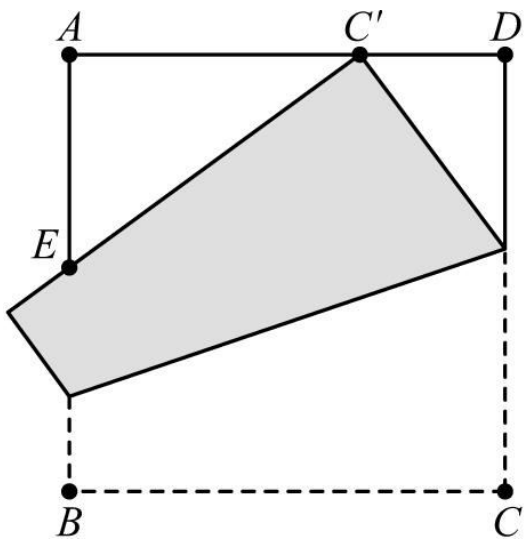

A square piece of paper has side length 1 and vertices $A, B, C,$ and D in that order. As shown in the figure, the paper is folded so that vertex C meets edge $\overline{AD}$ at point C', and edge $\overline{BC}$ intersects edge $\overline{AB}$ at point E. Suppose that $C'D = \frac{1}{3}$. What is the perimeter of $\Delta AEC'$?

$(\mathbf{A})\ 2 \qquad (\mathbf{B})\ 1+\frac{2}{3}\sqrt{3} \qquad (\mathbf{C})\ \frac{13}{6} \qquad (\mathbf{D})\ 1+\frac{3}{4}\sqrt{3} \qquad (\mathbf{E})\ \frac{7}{3}$

Problem 22

Ang, Ben, and Jasmin each have 5 blocks, colored red, blue, yellow, white, and green; and there are 5 empty boxes. Each of the people randomly and independently of the other two people places one of their blocks into each box. The probability that at least one box receives 3 blocks all of the same color is $\frac{\boldsymbol{m}}{\boldsymbol{n}}$, where $\boldsymbol{m}$ and $\boldsymbol{n}$ are relatively prime positive integers. What is $\boldsymbol{m}+\boldsymbol{n}$?

$(\mathbf{A})\ 47 \qquad (\mathbf{B})\ 94 \qquad (\mathbf{C})\ 227 \qquad (\mathbf{D})\ 471 \qquad (\mathbf{E})\ 542$

Problem 23

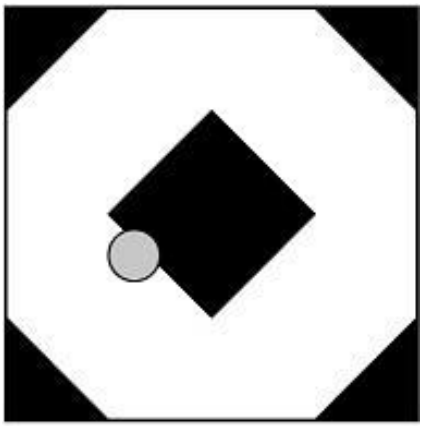

A square with side length 8 is colored white except for 4 black isosceles right triangular regions with legs of length 2 in each corner of the square and a black diamond with side length 2\sqrt2 in the center of the square, as shown in the diagram. A circular coin with diameter 1 is dropped

onto the square and lands in a random location where the coin is completely contained within the square. The probability that the coin will cover part of the black region of the square can be written as $\frac{1}{196}(a + b\sqrt{2} + \pi)$, where a and b are positive integers. What is $a + b$?

$(\mathbf{A})\ 64 \qquad (\mathbf{B})\ 66 \qquad (\mathbf{C})\ 68 \qquad (\mathbf{D})\ 70 \qquad (\mathbf{E})\ 72$

Problem 24

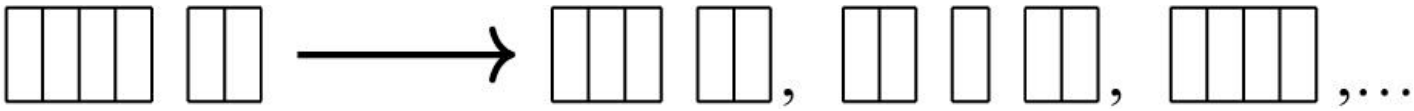

Arjun and Beth play a game in which they take turns removing one brick or two adjacent bricks from one "wall" among a set of several walls of bricks, with gaps possibly creating new walls. The walls are one brick tall. For example, a set of walls of sizes 4 and 2 can be changed into any of the following by one move: (3, 2), (2, 1, 2), (4), (4, 1), (2, 2), or (1, 1, 2).

Arjun plays first, and the player who removes the last brick wins. For which starting configuration is there a strategy that guarantees a win for Beth?

$(\mathbf{A})\ (6,1,1) \qquad (\mathbf{B})\ (6,2,1) \qquad (\mathbf{C})\ (6,2,2) \qquad (\mathbf{D})\ (6,3,1) \qquad (\mathbf{E})\ (6,3,2)$

Problem 25

Let S be the set of lattice points in the coordinate plane, both of whose coordinates are integers between 1 and 30, inclusive. Exactly 300 points in S lie on or below a line with equation $y = mx$. The possible values of m lie in an interval of length $\frac{a}{b}$, where a and b are relatively prime positive integers. What is $a + b$?

$(\mathbf{A})\ 31 \qquad (\mathbf{B})\ 47 \qquad (\mathbf{C})\ 62 \qquad (\mathbf{D})\ 72 \qquad (\mathbf{E})\ 85$

MAA
MATHEMATICAL ASSOCIATION OF AMERICA

These problems are copyright © Mathematical Association of America.

Answer Key

1. D
2. D
3. C
4. B
5. B
6. C
7. D
8. A
9. D
10. A
11. D
12. C
13. B
14. B
15. B
16. C
17. C
18. C
19. D
20. D
21. A
22. D
23. C
24. B
25. E